EE361: Control Systems

Quiz 5

Mon May 6 *Spring 2019*

Problem 1

Each of the following plots shows poles and zeros of an open-loop transfer function $G(s)$ with unity feedback. Sketch the root locus of the closed-loop system for $0 < K < \infty$.

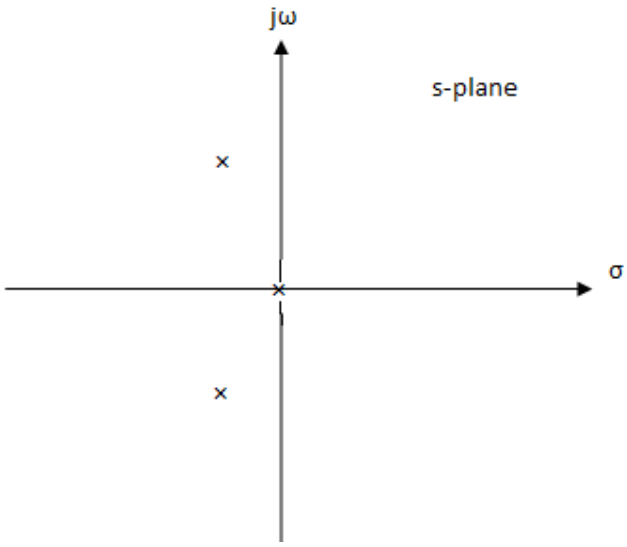

Figure 1: (a)

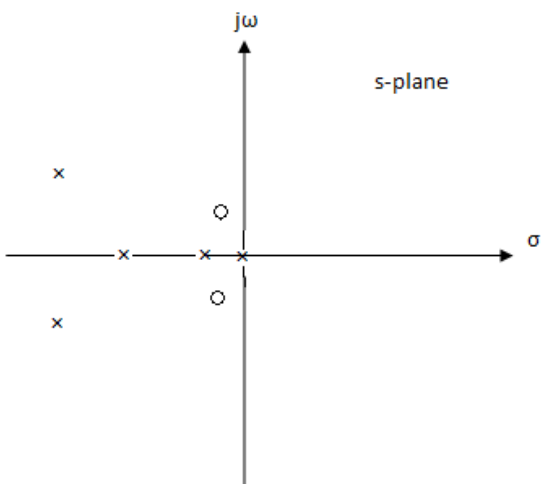

Figure 2: (b)

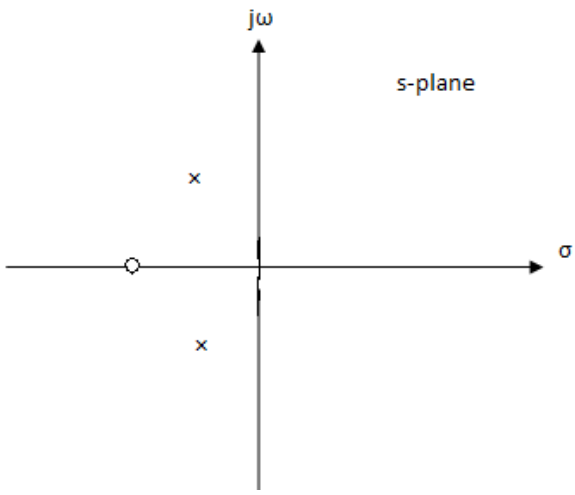

Figure 3: (c)